Labsheet 3.2 Question B

B. Write the shortest possible message to tell how to draw each triangle below.

1.

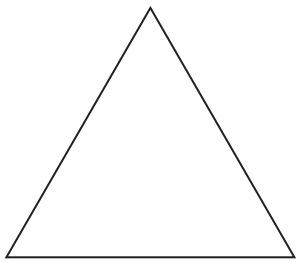

2.

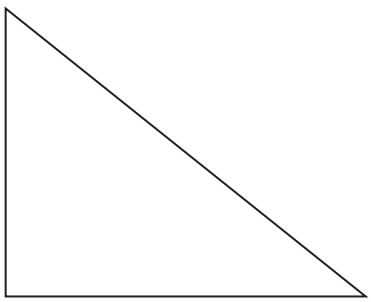

3.

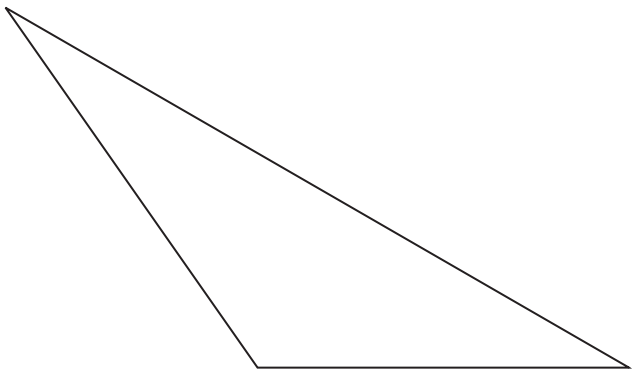

4.

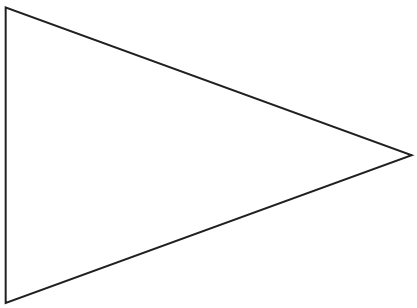

Copyright © Pearson Education, Inc., or its affiliates. All Rights Reserved.